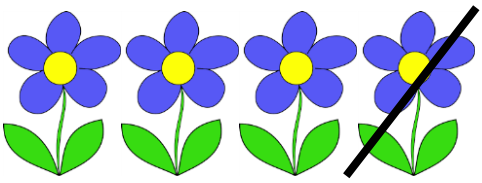

ZADATAK: Izračunaj!

4 – 1 =

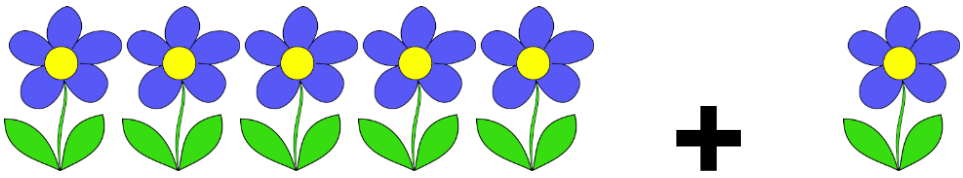

5 + 1 =

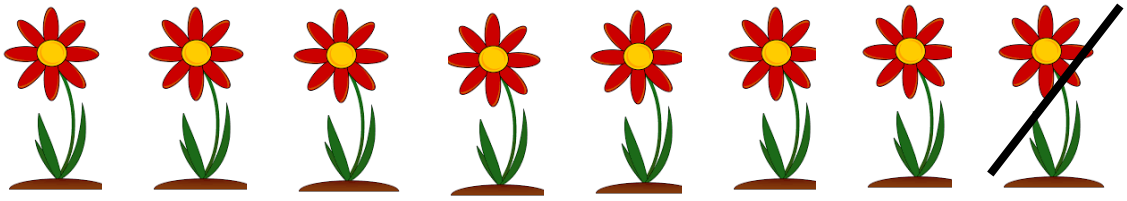

8 – 1 =

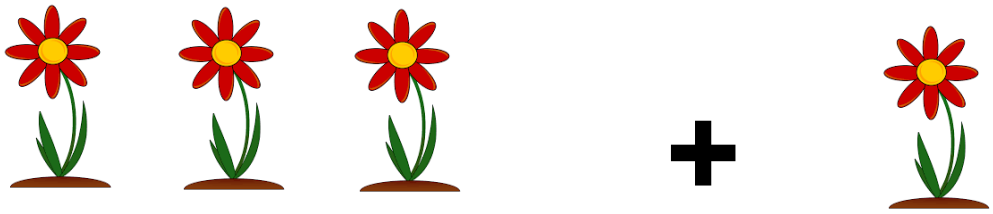

3 + 1 =

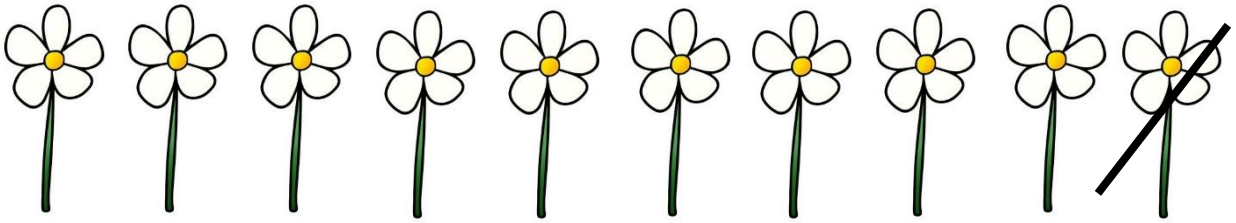

10 – 1 =

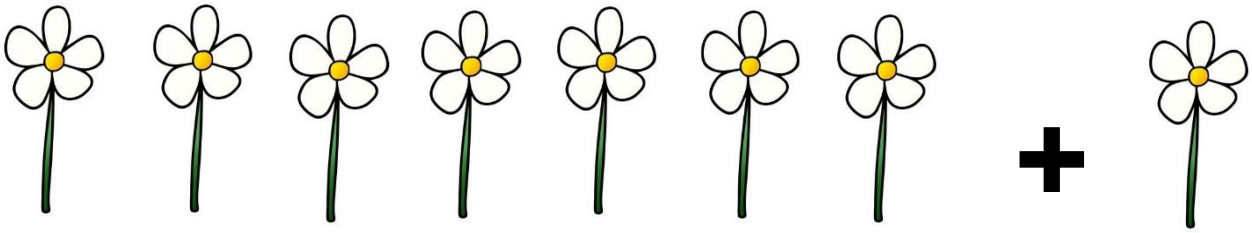

7 + 1 =