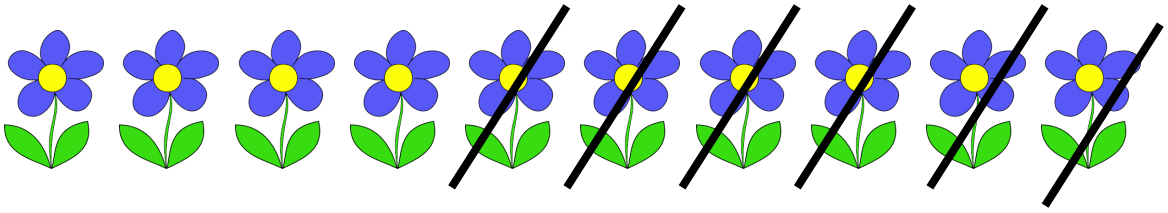

ZADATAK: Izračunaj!

10 - 6 =

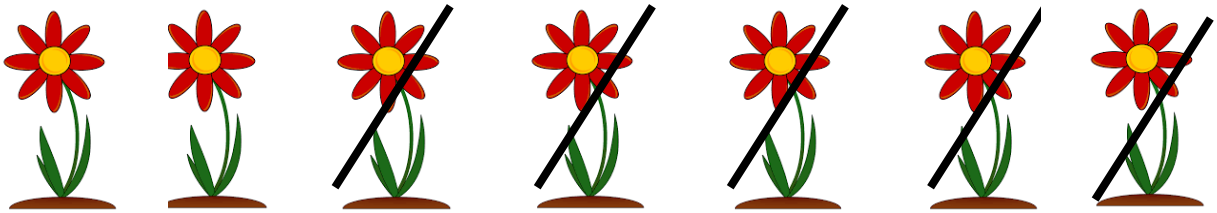

7 - 5 =

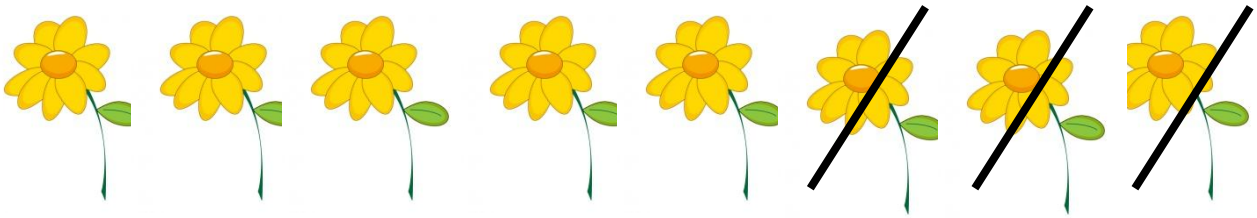

8 - 3 =

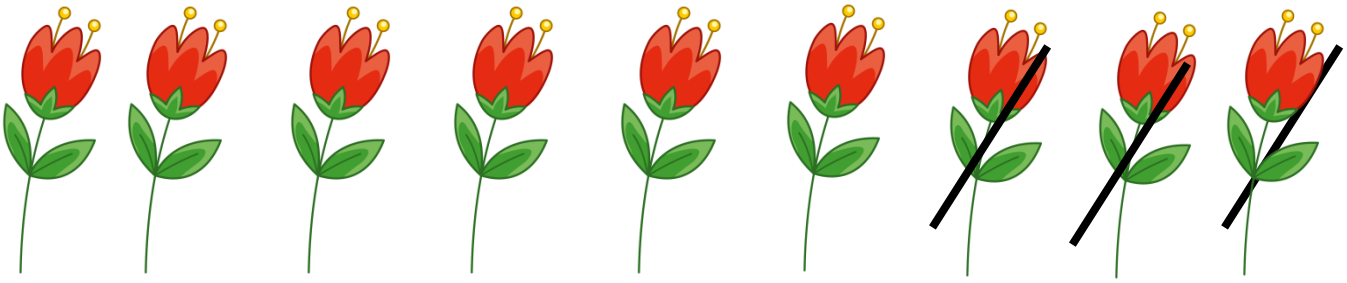

9 - 3 =

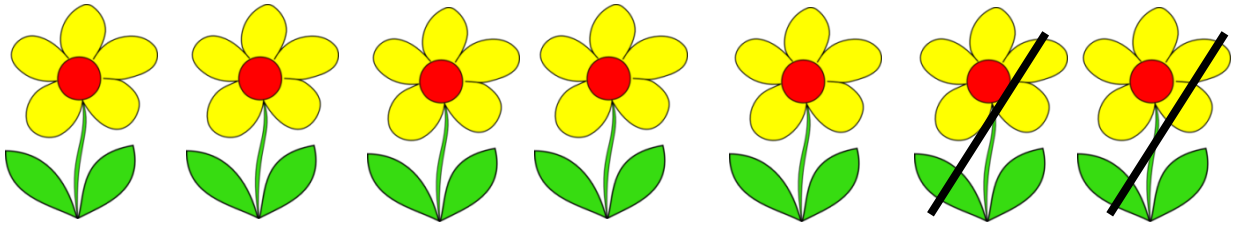

7 - 2 =